Morgenhæfte 2
Matematik

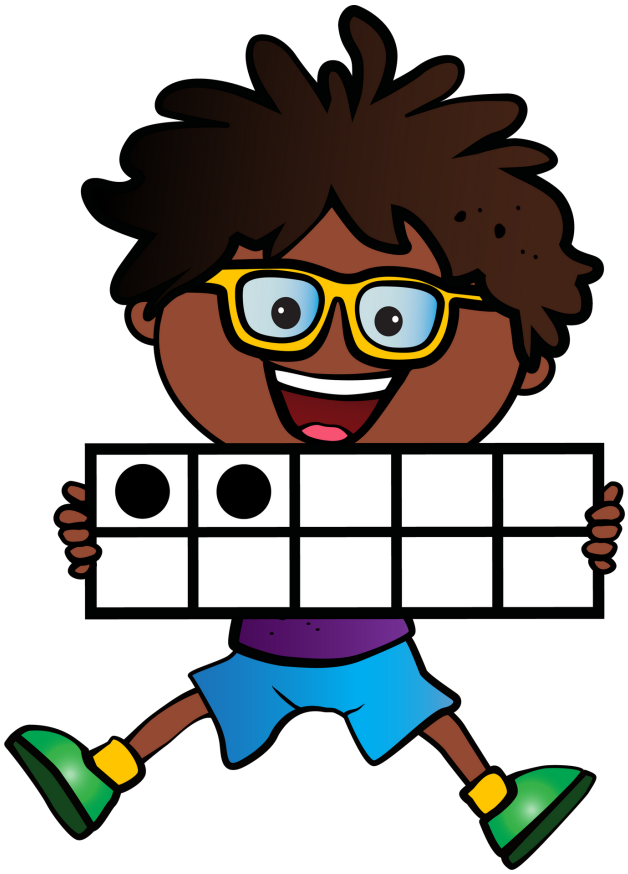

Navn: _____

Klasse: _____

©Skoleguf.com

SKRIV 2-TALLER

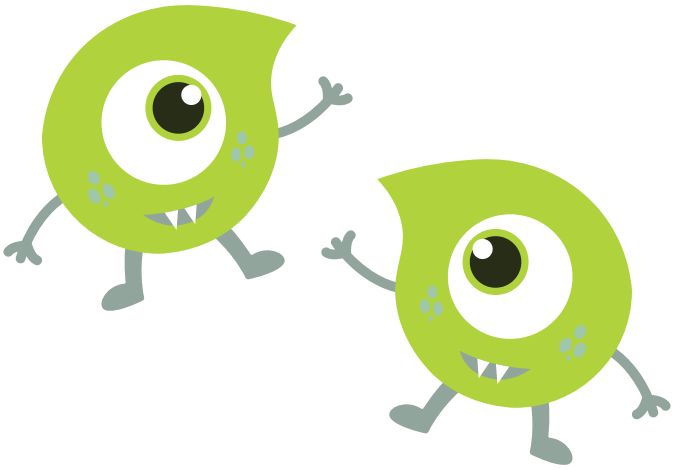

2

to

2 2 2 2 2

2 2 2 2 2

to to to to

to to to to

©Skoleguf.com

Følg stregerne

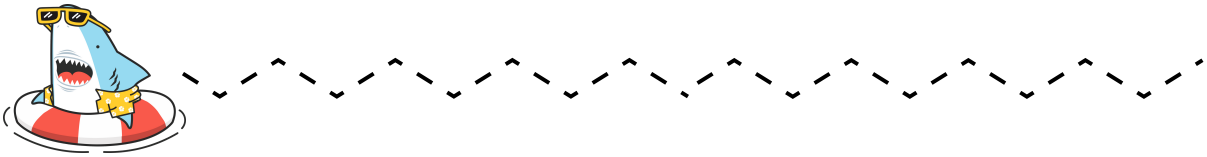

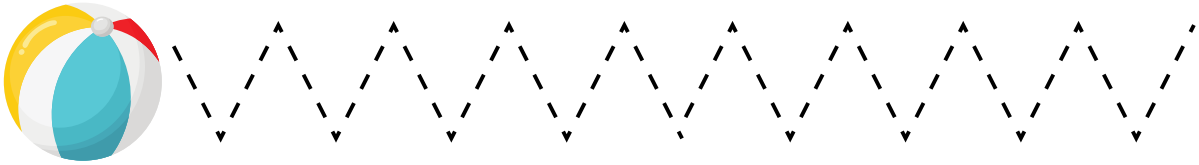

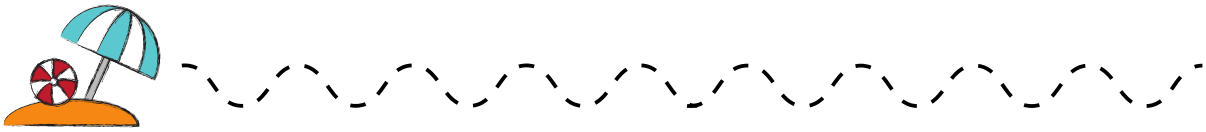

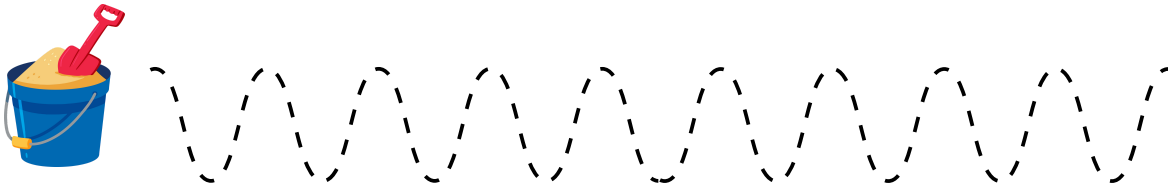

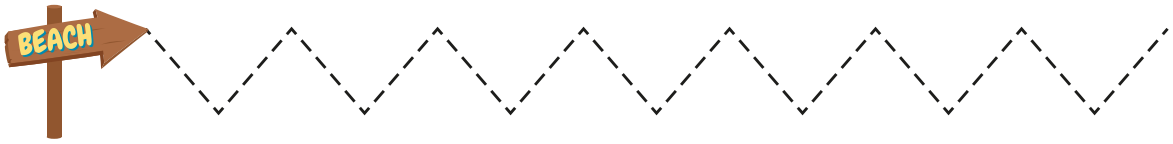

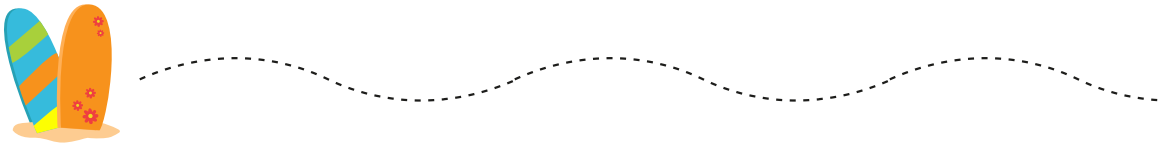

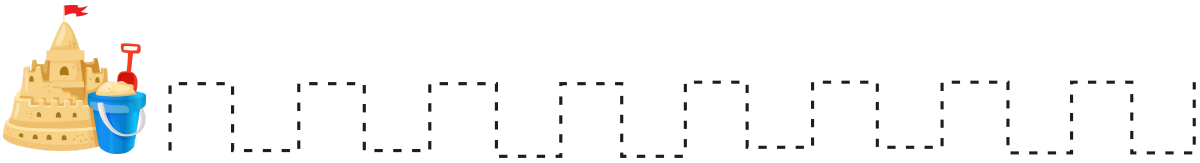

©Skoleguf.com

Farv

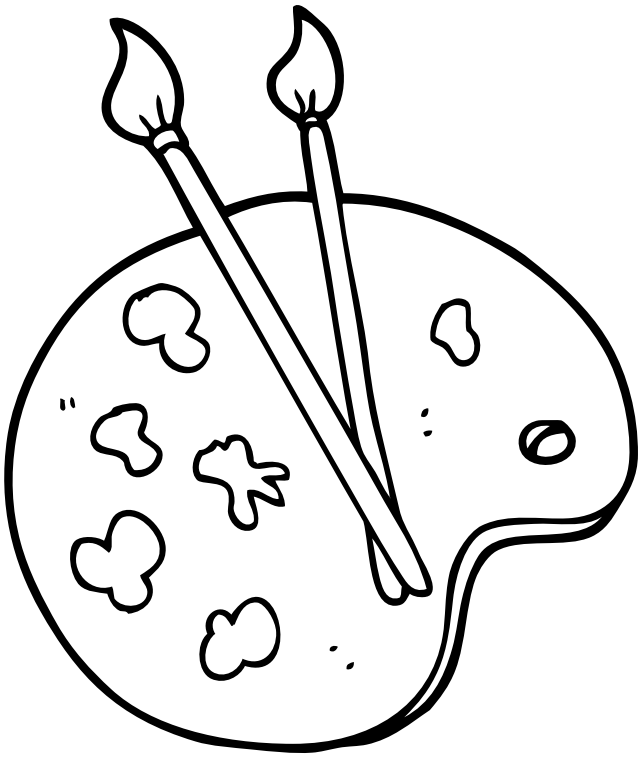

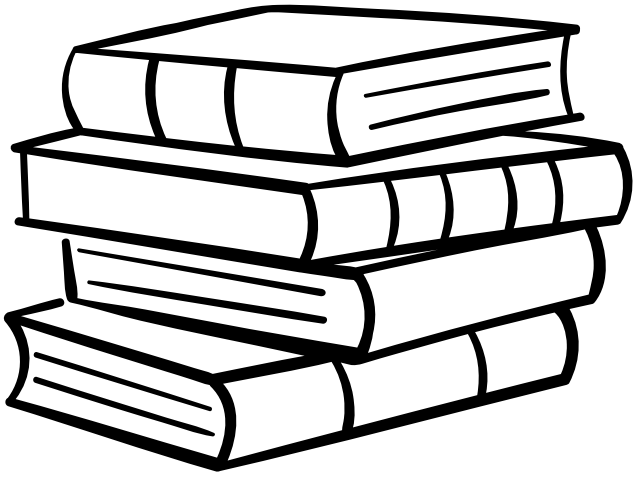

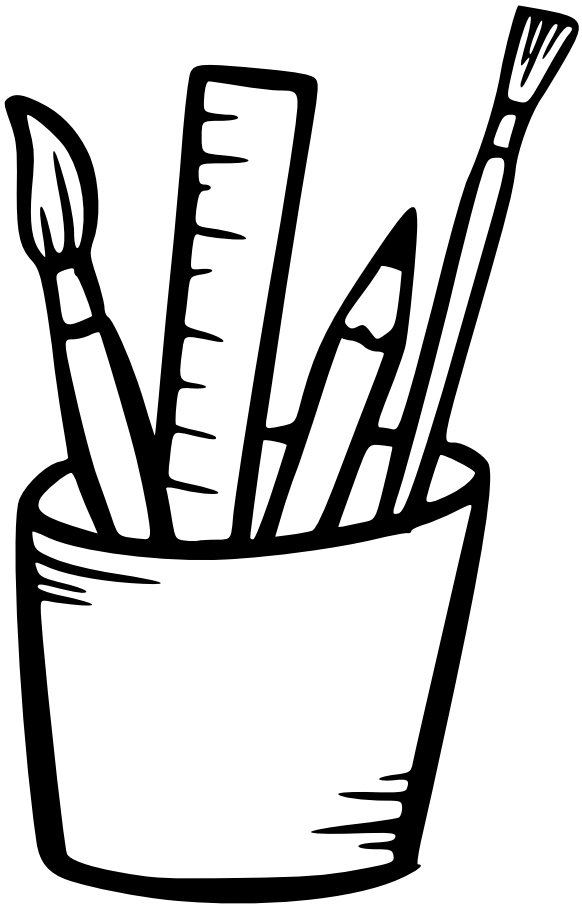

©Skoleguf.com

Tallene 6–10

Skriv oven på tallene, tæl og farvelæg

6

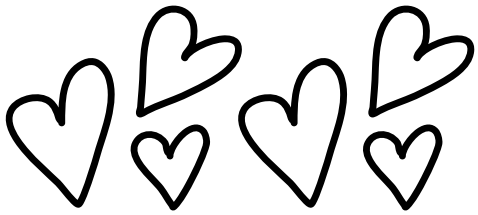

7

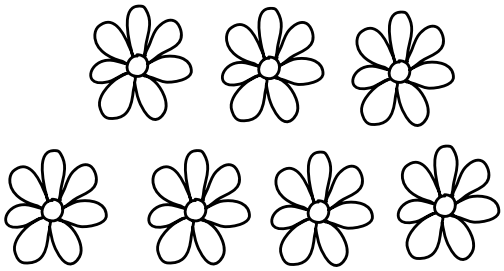

8

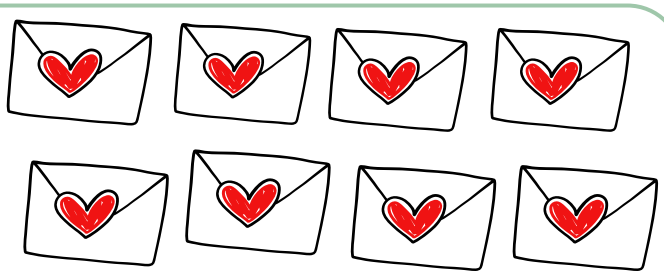

9

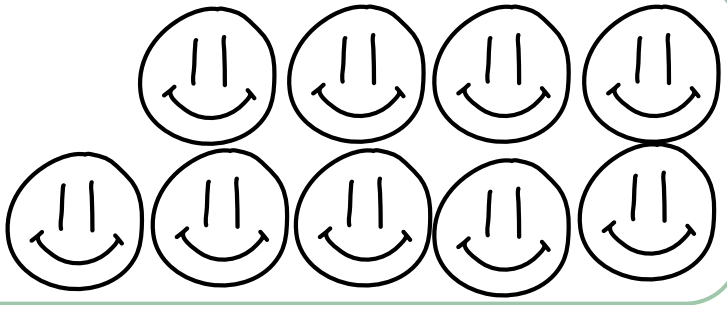

10

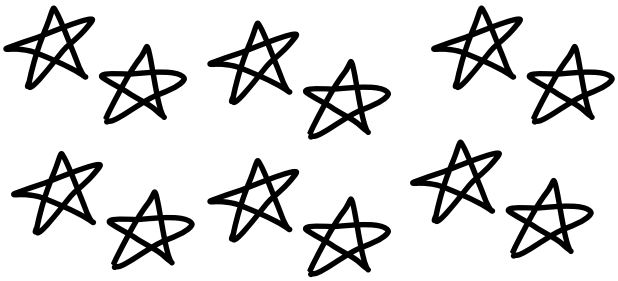

©Skoleguf.com

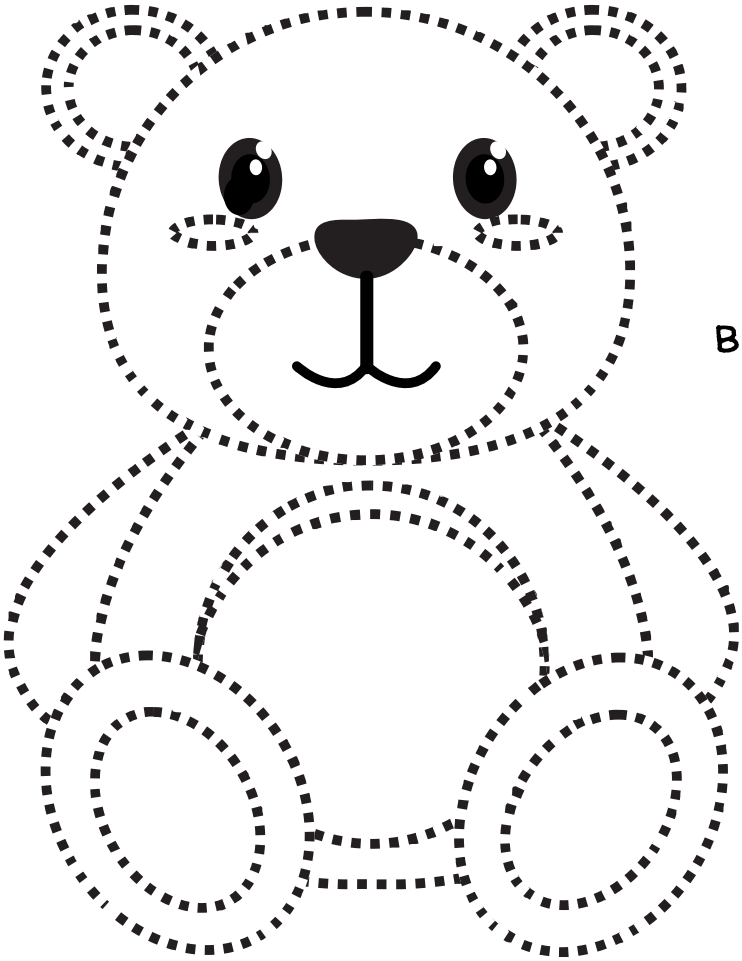

FØLG PRIKKERNE MED BLYANTEN OG FARVELÆG BAMSEN

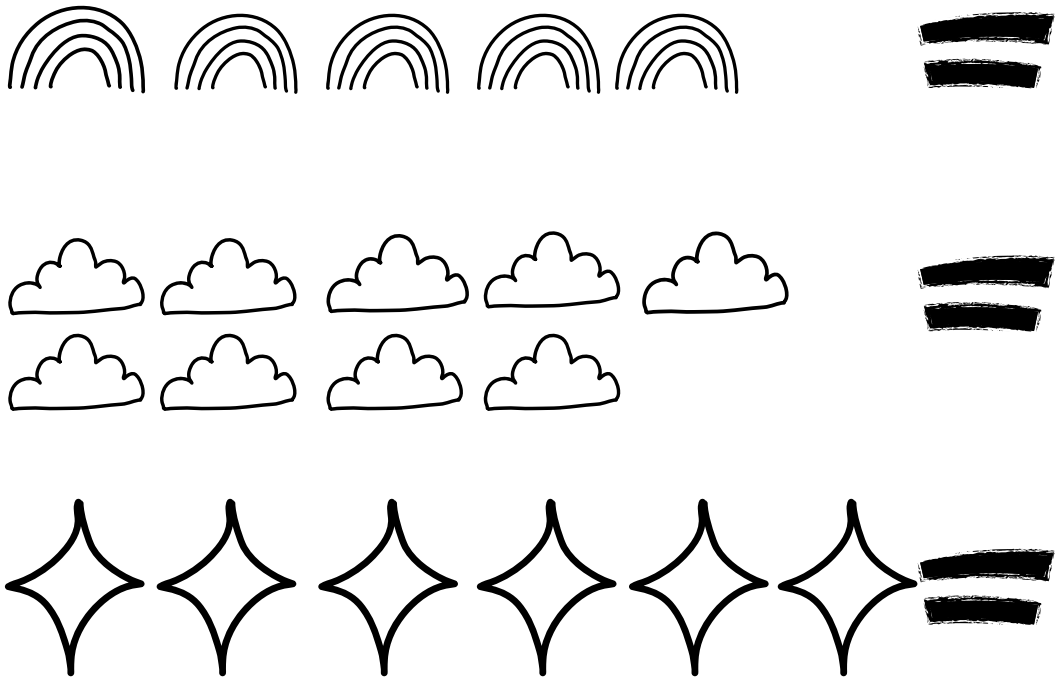

TÆL

©Skoleguf.com

GÅ IGENNEM LABYRINTERNE

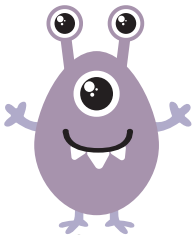

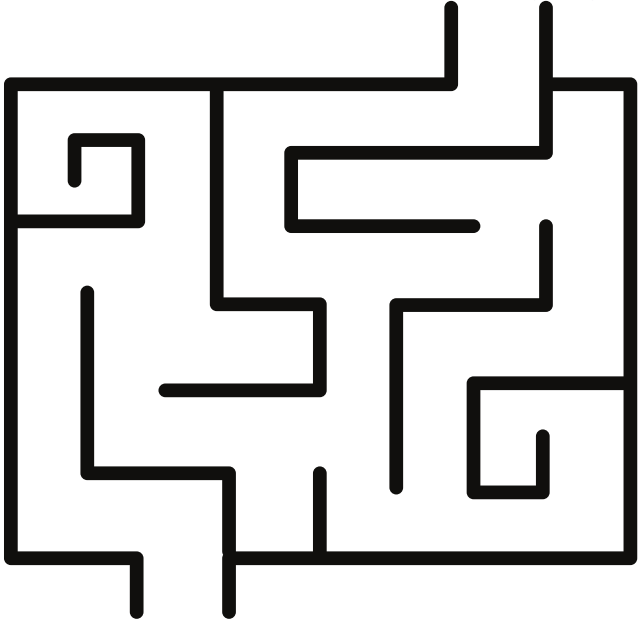

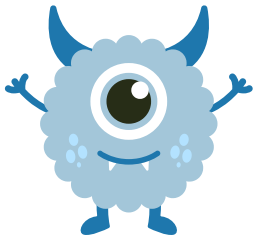

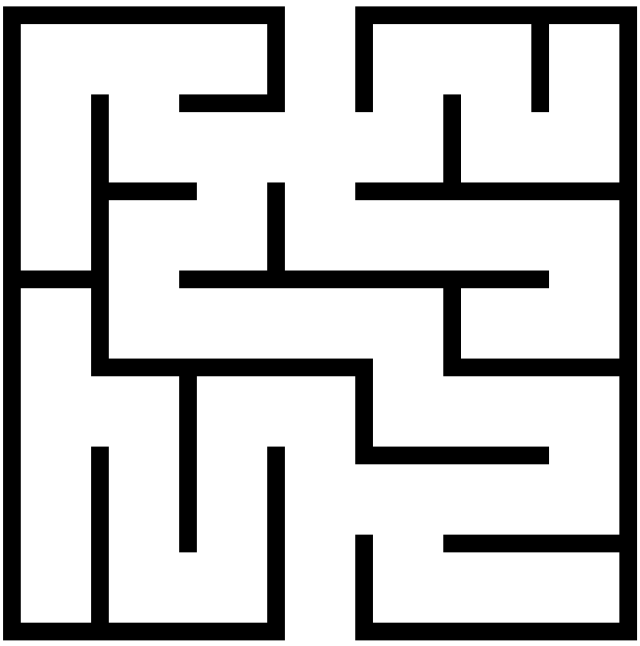

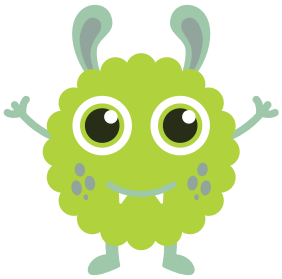

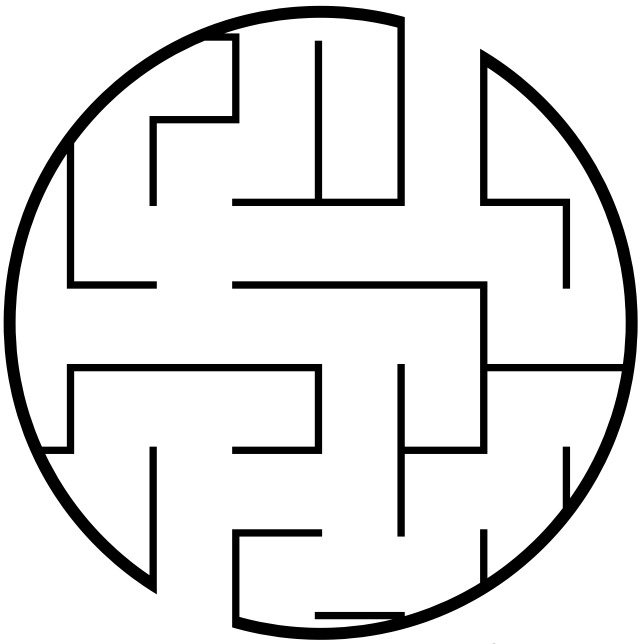

©Skoleguf.com

Fra prik til prik og farvelæg

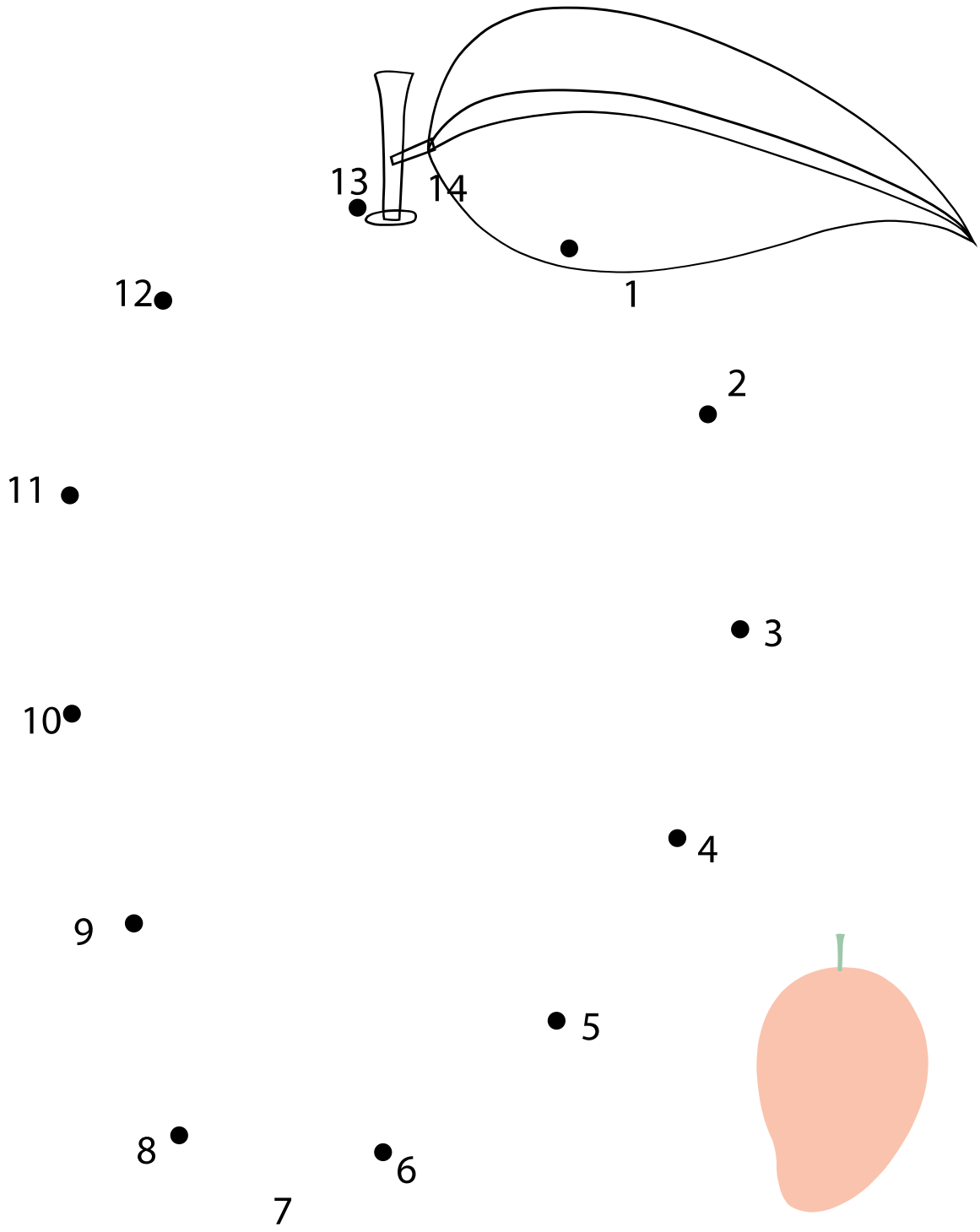

©Skoleguf.com

Udfyld Talormen

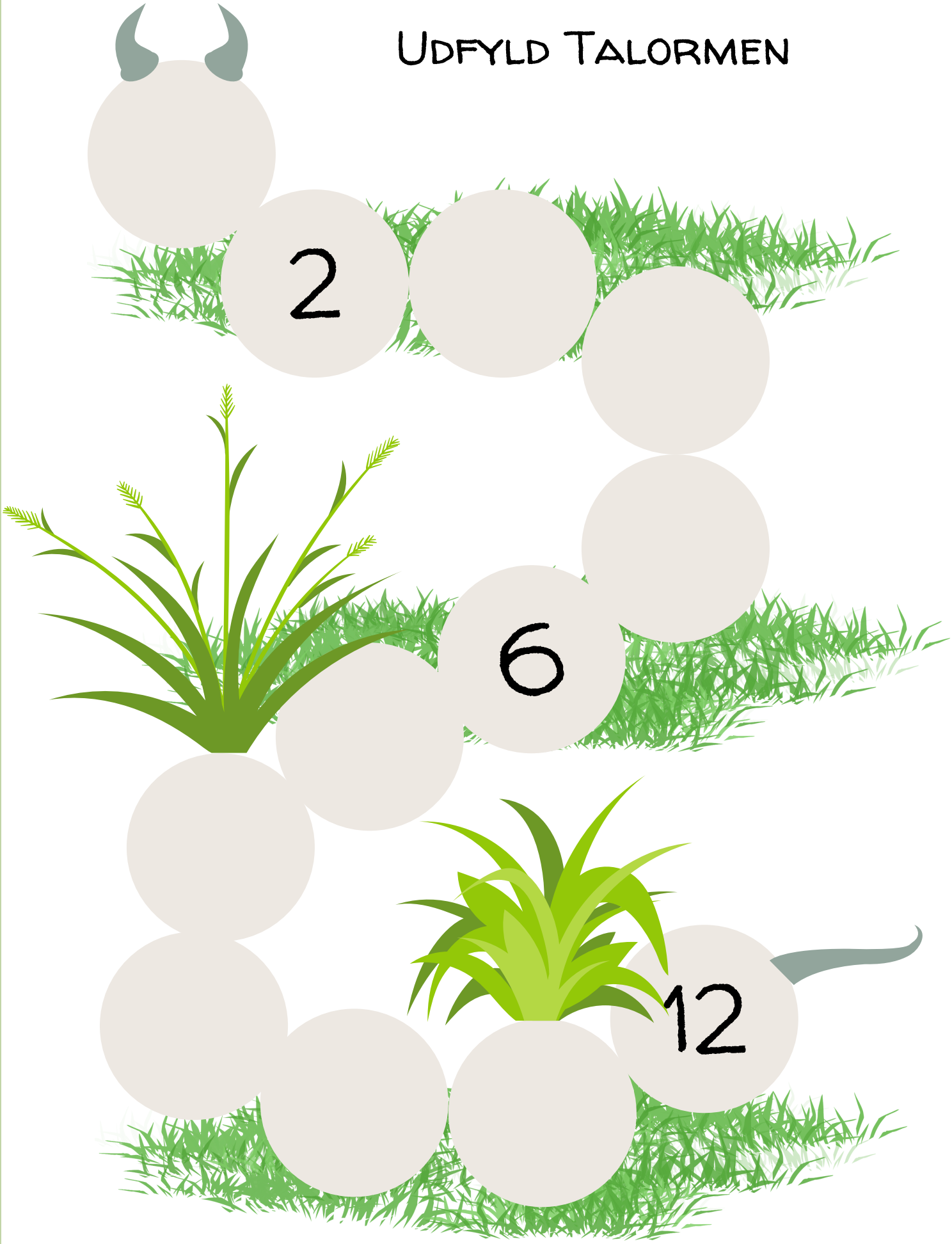

©Skoleguf.com

TÆL BLOMSTERNE

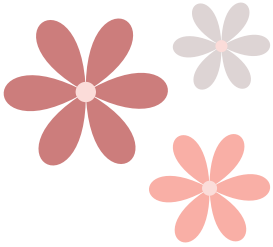

= .....

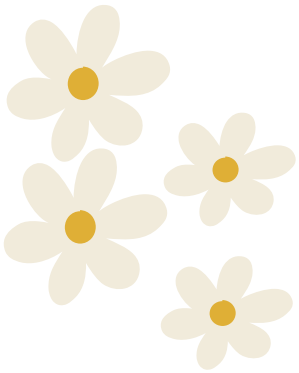

= .....

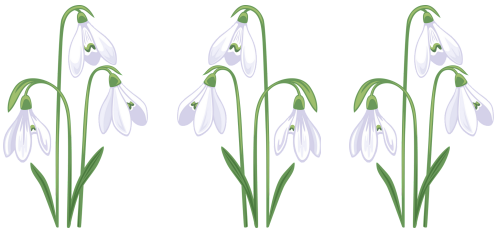

= .....

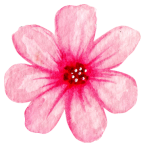

= .....

= .....

= .....

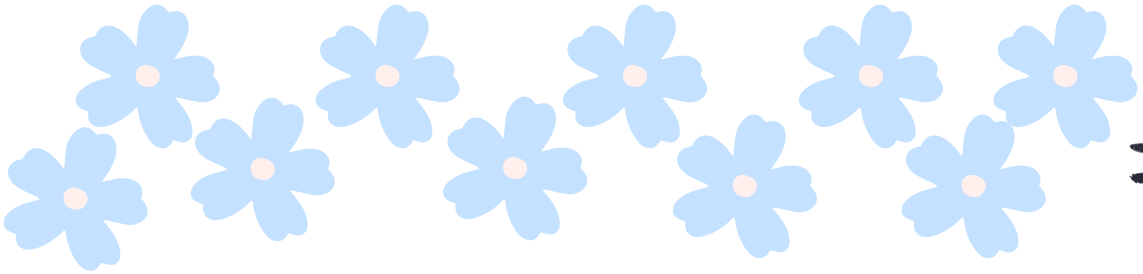

= .....

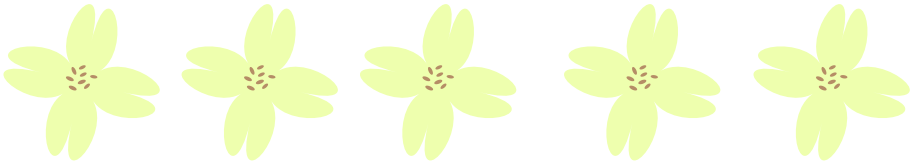

= .....

©Skoleguf.com

Hvor mange af hver?

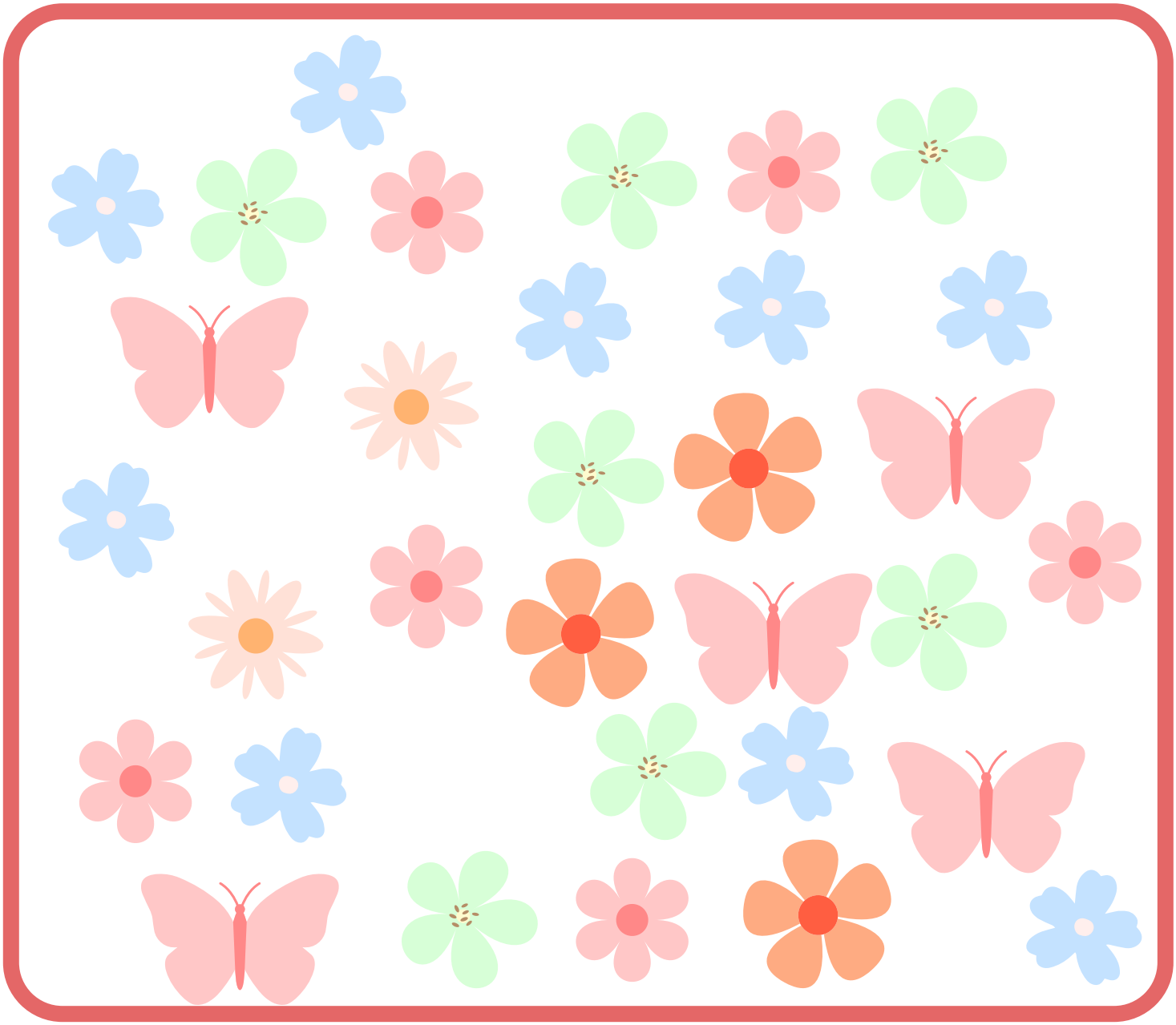

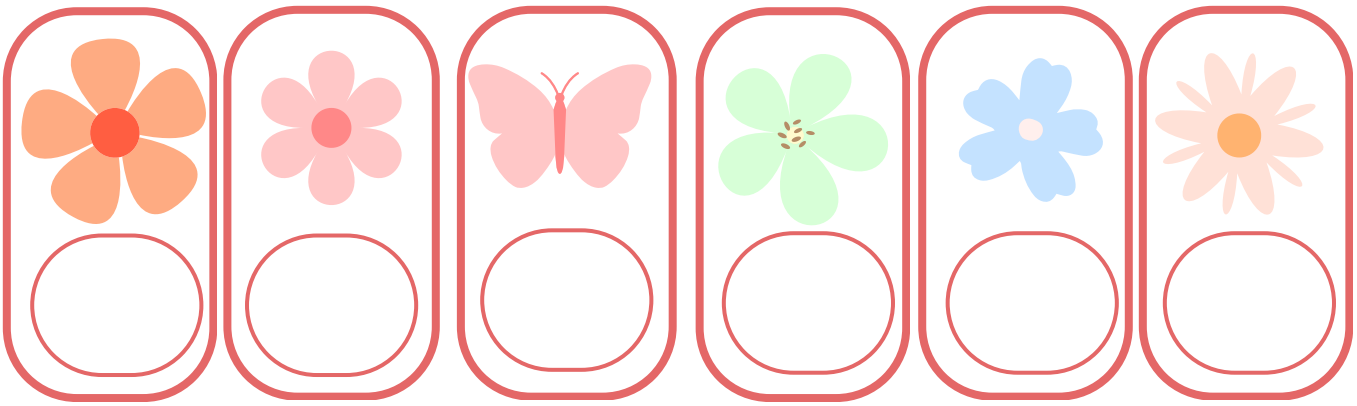

©Skoleguf.com

Tak for downloading af vores materiale, som er udarbejdet af SkoleGuf.com

Kopiering må kun finde sted på institutioner eller virksomheder, der har indgået aftale med Copydan Tekst & Node, og kun inden for de rammer, der er nævnt i aftalen.

Illustration på forsiden er fra LillySillyBilly

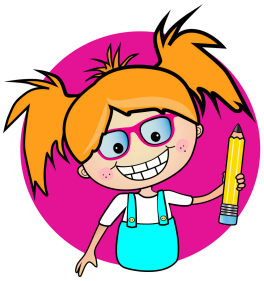

©Skoleguf.com